Time on the Clock (A)

Write the time as shown by each clock in digital format.

1

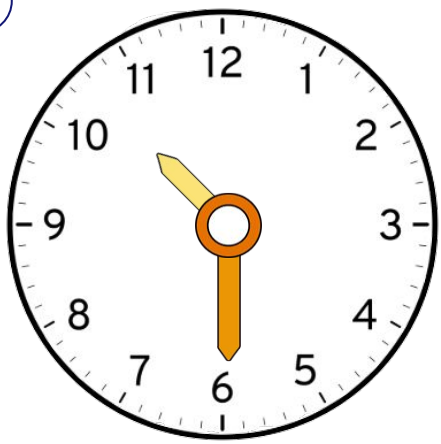

__ __ : __ __

2

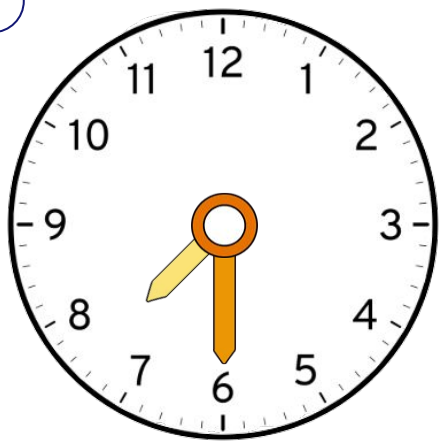

__ __ : __ __

3

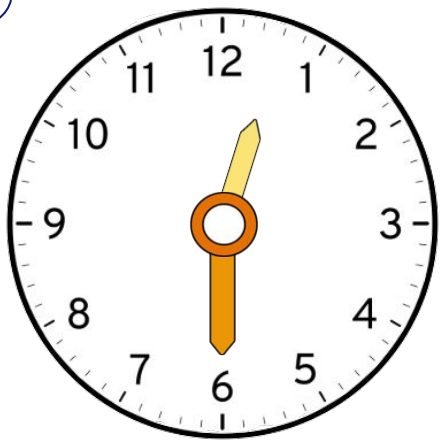

__ __ : __ __

4

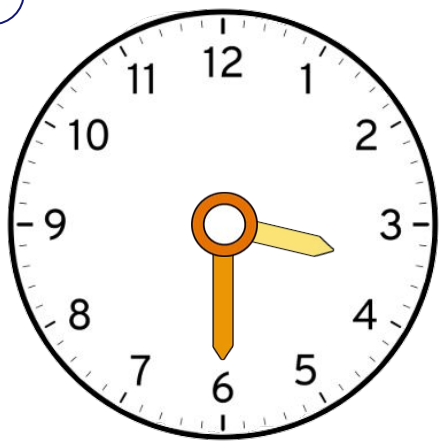

__ __ : __ __

5

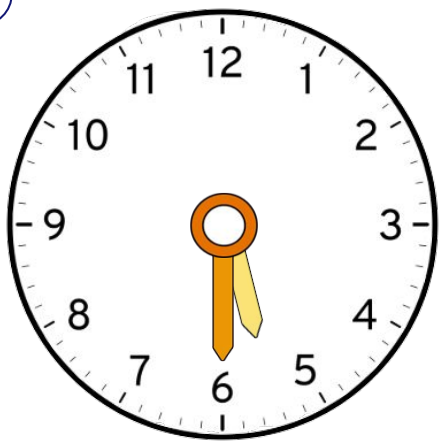

__ __ : __ __

6

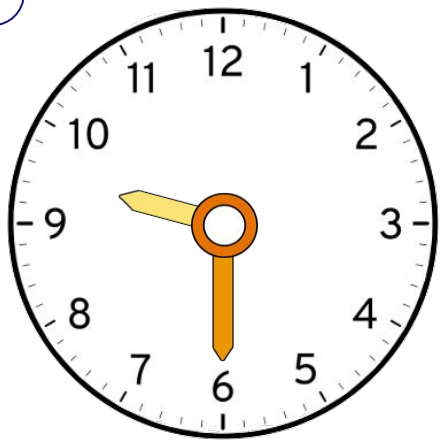

__ __ : __ __